Exercise 1 [Kindly note down in your copy]

A. Look at the shapes and fill in the boxes.

1.

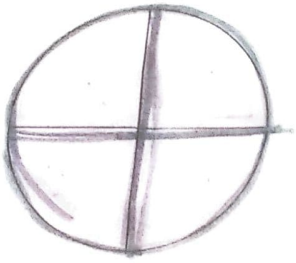

=

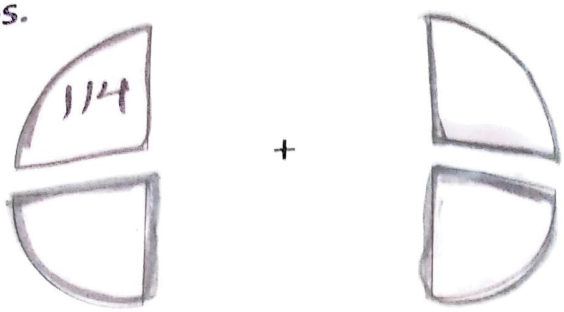

1 = $\frac{1}{4} + \frac{1}{4} + \frac{1}{4} + \frac{1}{4}$

2.

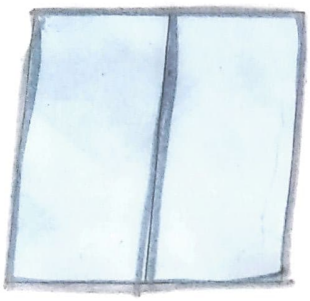

=

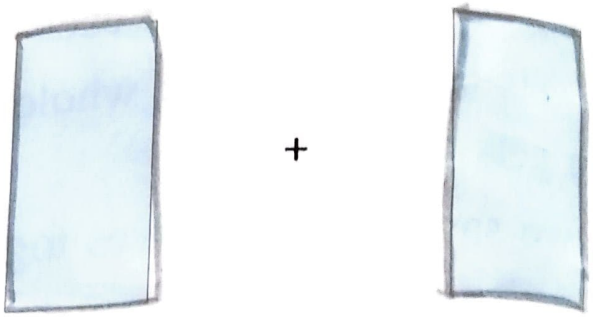

1 = 1/2 + 1/2

3.

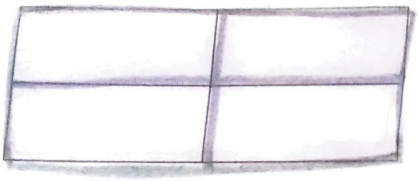

=

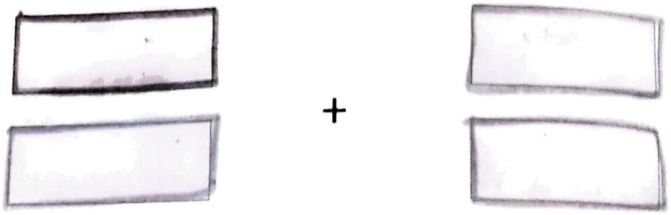

1 = 1/4 + 1/4 + 1/4 + 1/4

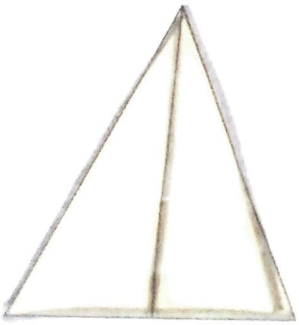

=

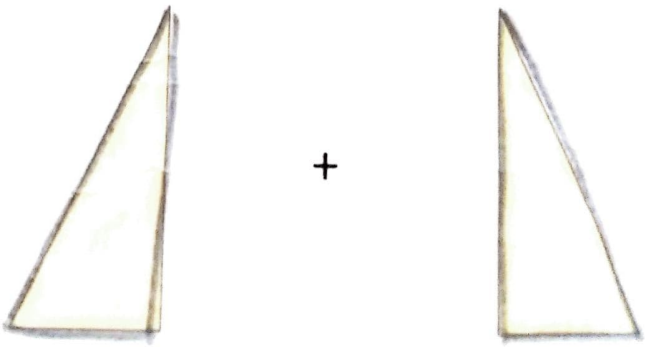

1 = 1/2 + 1/2

B. Colour one half of each of the shapes.

1. 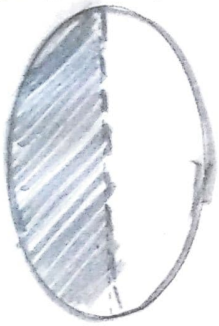

2. 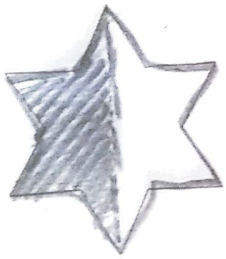

3. 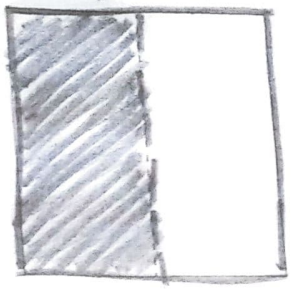

4. 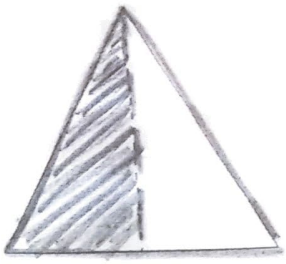

5. 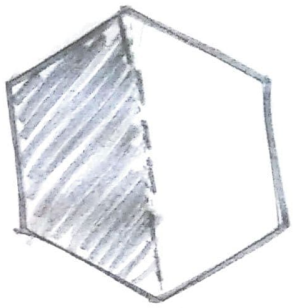

6. 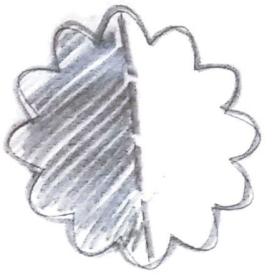

C. Colour one quarter of each of the shapes.

1. 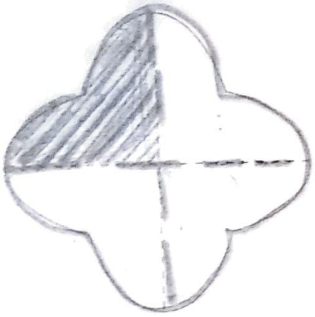

2. 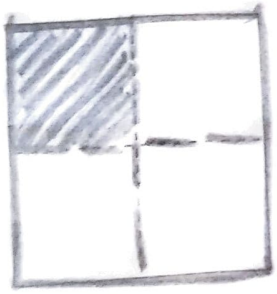

3. 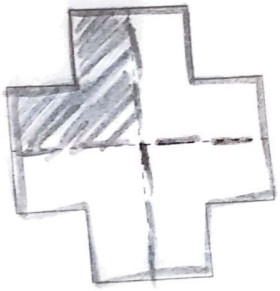

4. 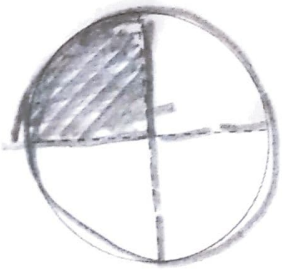

5. 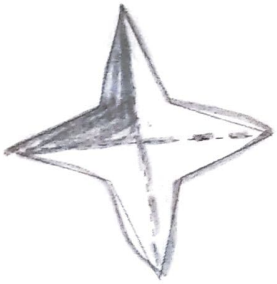

6. 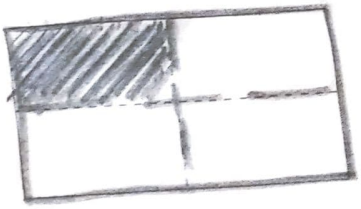

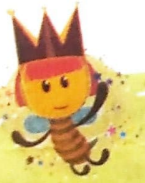

MATHS FUN

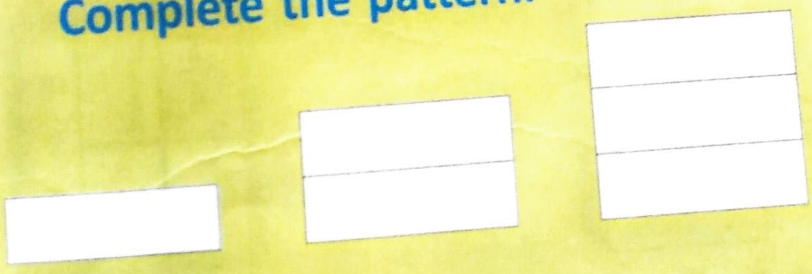

Complete the pattern.

_____ _____